STUDENT RESOURCE
MATH • DANCE

Observation Worksheet

Name: _____ **Date:** _____

Draw the shapes you see and record how many sides there are and if the sides are equal or unequal.

Number of corners: _____

Are the sides:
Equal or Unequal

Number of corners: _____

Are the sides:
Equal or Unequal

Number of corners: _____

Are the sides:
Equal or Unequal

Number of corners: _____

Are the sides:
Equal or Unequal

Number of corners: _____

Are the sides:
Equal or Unequal

Number of corners: _____

Are the sides:
Equal or Unequal

© INTEGRATED, 2024.

Shape Cards

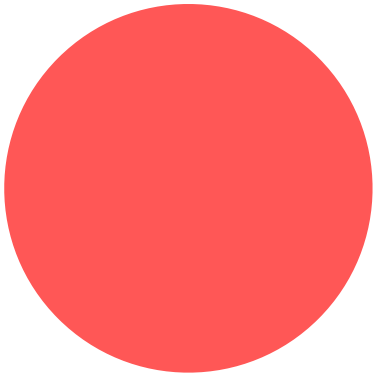

circle

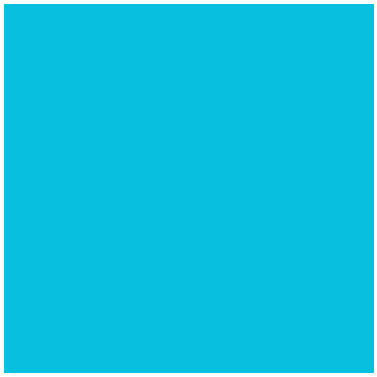

square

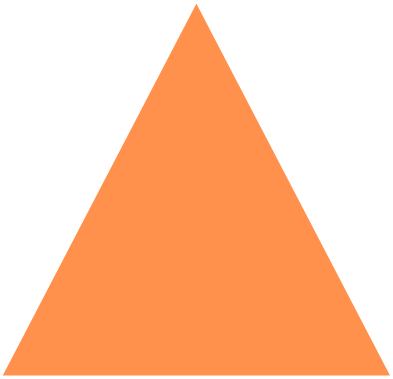

triangle

rectangle

© INTEGRATED, 2024.

Shape Cards

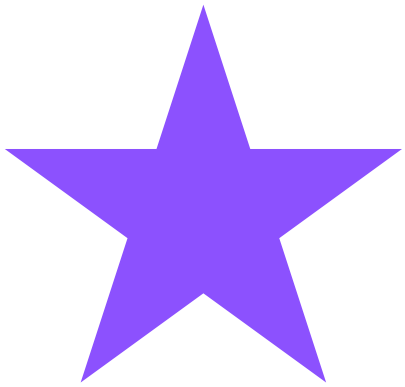

star

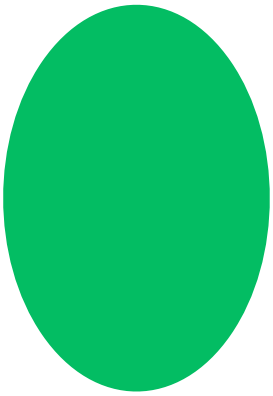

oval

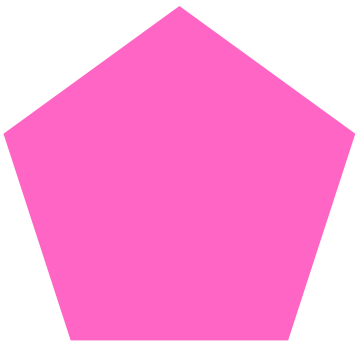

pentagon

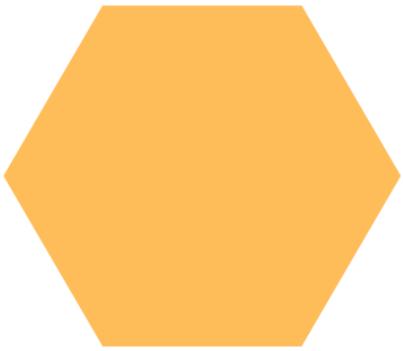

hexagon

© INTEGRATED, 2024.

Shape Cards

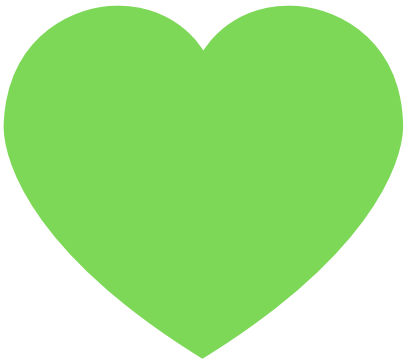

heart

trapezoid

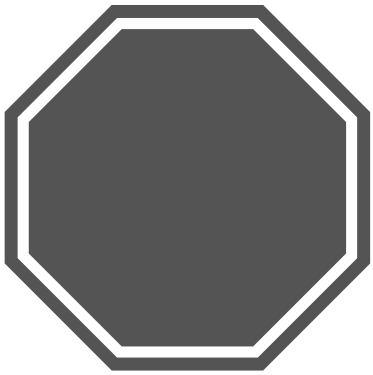

octagon

rhombus

© INTEGRATED, 2024.